#1

Simplify the expression

$$(x + 10) + 9$$

Show your work

#2

Simplify the expression

$$(9 + x) + 9$$

Show your work

#3

Simplify the expression

$$9 + (x + 10)$$

- $9 + 10$
- $19 - x$
- $19 + x$
- $19x$

Show your work

TeachMe, Inc. ©2025 All rights reserved.

#4

Simplify the expression

$$8(5+8x)$$

- $40x+64$
- $40x+64x$
- $40+64x$
- $40+64$

Show your work

#5

Simplify the expression

$$10(10x)$$

Show your work

#6

Simplify the expression

$$2(7x)$$

Show your work

TeachMe, Inc. ©2025 All rights reserved.

#7

Simplify the expression

$$7(8x + 10)$$

Show your work

#8

Simplify the expression

$$(4 + 3x)4$$

Show your work

#9

Simplify the expression

$$(9 + x) + 5$$

- $9 + 5$
- $14 + x$
- $14x$
- $14 - x$

Show your work

TeachMe, Inc. ©2025 All rights reserved.

#10

Simplify the expression

$$10(9x)$$

Show your work

#11

Simplify the expression

$$(5 + x) + 8$$

- $5 + 8$
- $13 - x$
- $13 + x$
- $13x$

Show your work

#12

Simplify the expression

$$(1 + x) + 5$$

Show your work

TeachMe, Inc. ©2025 All rights reserved.

Question	Answer
#1	19+x
#2	18+x
#3	choice 3
#4	choice 3
#5	100x
#6	14x
#7	70+56x
#8	16+12x
#9	choice 2
#10	90x
#11	choice 3
#12	6+x

TeachMe, Inc. ©2025 All rights reserved.