#1

What is the range?

5,3,5,7,3

Show your work

#2

What is the range?

10,7,1,4,10

- 9
- 10
- 8
- 12

Show your work

#3

What is the mean? Round to one decimal place.

7,8,5,8,5

- 6.6
- 7
- 5.7
- 6.8

Show your work

TeachMe, Inc. ©2025 All rights reserved.

#4

What is the mean? Round to one decimal place.

3,7,4,4,6

- 4.8
- 3.6
- 4.3
- 3.4

Show your work

#5

What is the range?

5,5,9,1,6

Show your work

#6

What is the mean? Round to one decimal place.

8,7,10,2,6

- 6.6
- 5.9
- 5
- 4.7

Show your work

TeachMe, Inc. ©2025 All rights reserved.

#7

What is the median?

5,2,6,4,6

Show your work

#8

What is the range?

7,3,1,3,4

Show your work

#9

What is the mode?

3,2,10,4,2,2

- 2
- 1
- 4
- 5

Show your work

TeachMe, Inc. ©2025 All rights reserved.

#10

What is the median?

8,3,3,10,8

- 7
- 11
- 8
- 5

Show your work

#11

What is the mean? Round to one decimal place.

8,3,1,6,5

Show your work

#12

What is the mean? Round to one decimal place.

5,9,2,4,10

Show your work

TeachMe, Inc. ©2025 All rights reserved.

Question	Answer
#1	4
#2	9
#3	6.6
#4	4.8
#5	8
#6	6.6
#7	5
#8	6
#9	2
#10	8
#11	4.6
#12	6

TeachMe, Inc. ©2025 All rights reserved.