#1

Simplify by combining like terms

$$x - 5x + 8x$$

- 9x
- −16x
- 4x
- −12x

Show your work

#2

Simplify by combining like terms

$$9x - 7x + x$$

- 2x
- −8x
- 8x
- 3x

Show your work

#3

Simplify by combining like terms

$$5x + 9x + 6x$$

Show your work

TeachMe, Inc. ©2025 All rights reserved.

#4

Simplify by combining like terms

$$8x - 9x - 2x$$

Show your work

#5

Simplify by combining like terms

$$6x + 2x$$

Show your work

#6

Simplify by combining like terms

$$3x + 5x - 10x$$

- $-19x$
- $-24x$
- $-2x$
- $16x$

Show your work

TeachMe, Inc. ©2025 All rights reserved.

#7

Simplify by combining like terms

$$x - 5x + 7x$$

- 3x
- −15x
- 15x
- 7x

Show your work

#8

Simplify by combining like terms

$$2x + 10x - 5x$$

- 23x
- 7x
- 14x
- −13x

Show your work

#9

Simplify by combining like terms

$$7x + x - 6x$$

- 2x
- −25x
- 4x
- −5x

Show your work

TeachMe, Inc. ©2025 All rights reserved.

#10

Simplify by combining like terms

$$7x - 10x - 9x$$

Show your work

#11

Simplify by combining like terms

$$x + 8x + 5x$$

- 14x
- 19x
- 20x
- 16x

Show your work

#12

Simplify by combining like terms

$$10x + 5x + 4x$$

Show your work

TeachMe, Inc. ©2025 All rights reserved.

Question	Answer
#1	choice 3
#2	choice 4
#3	20x
#4	-3x
#5	8x
#6	choice 3
#7	choice 1
#8	choice 2
#9	choice 1
#10	-12x
#11	choice 1
#12	19x

TeachMe, Inc. ©2025 All rights reserved.